Fraction to Decimal Conversion Quiz:

Name: _____

Fill in the table! Follow the first example. By the way, decimals should be rounded to the fourth decimal place if needed (ten thousandths place).

Image:	Fraction:	Decimal:	Number Line:
Example: 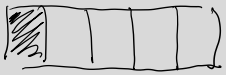	$\frac{1}{5}$	0.2	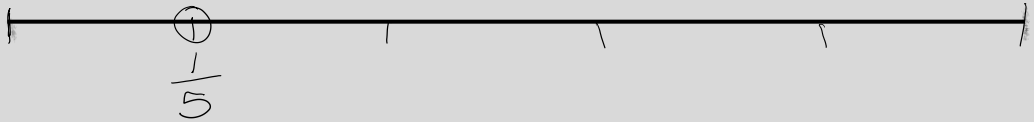
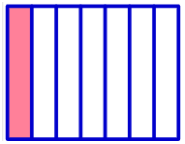			_____
	$\frac{1}{3}$		_____
		0.1667	_____
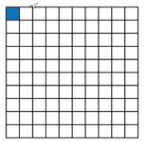			_____
	$\frac{1}{10}$		_____

Image	Fraction	Decimal	Number Line
			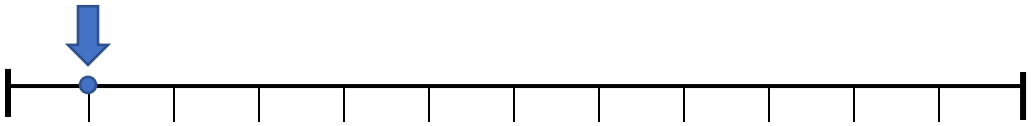
		0.1111	
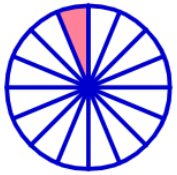			
	$\frac{1}{2}$		
		0.25	
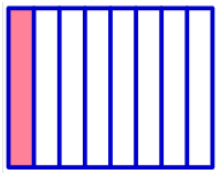			